How's The Weather Today?

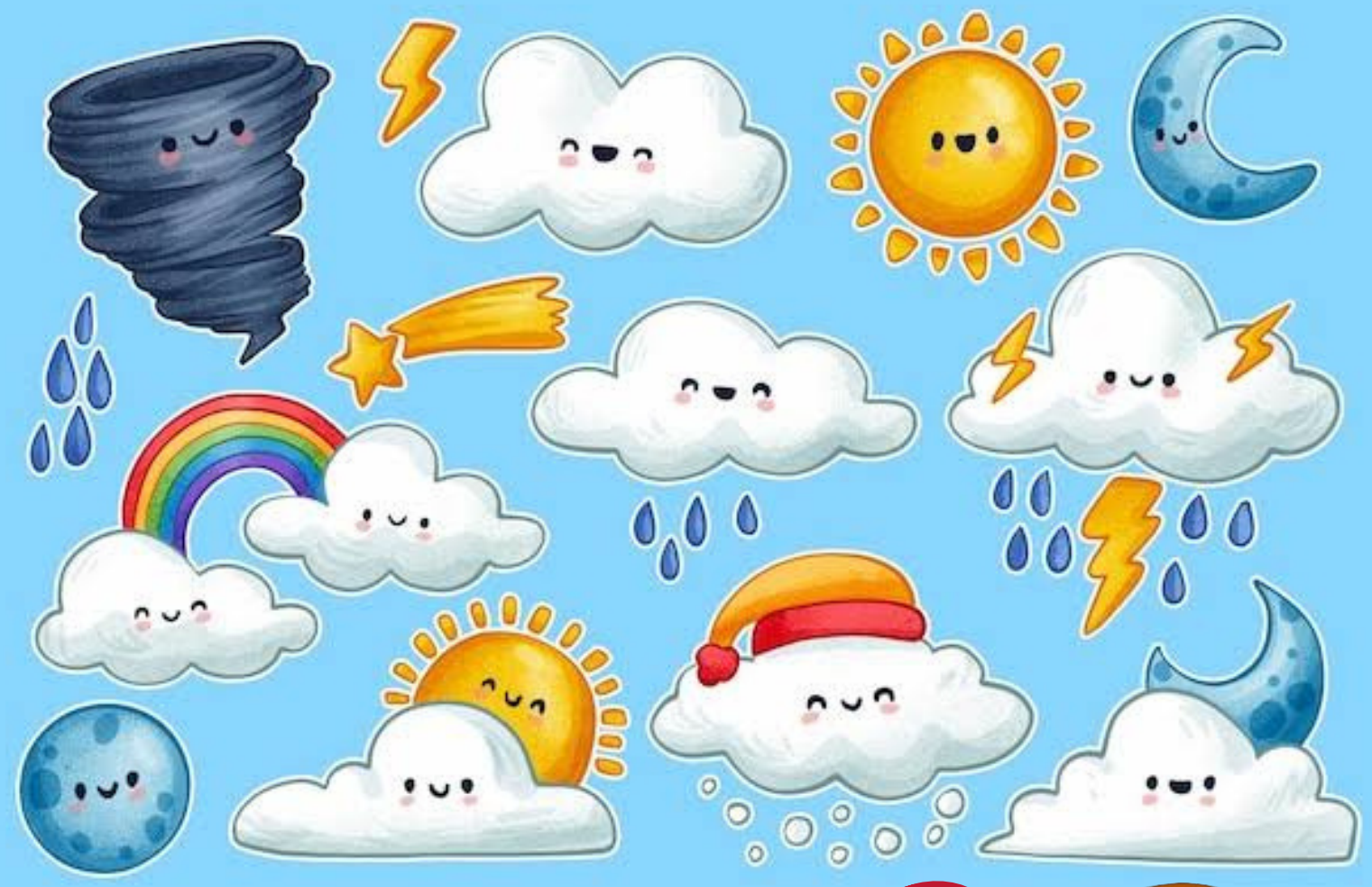

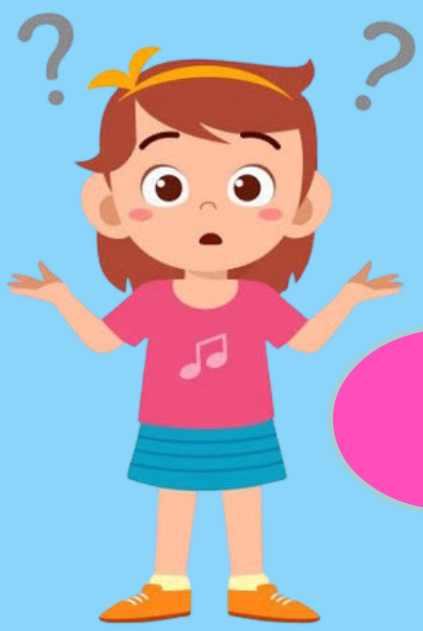

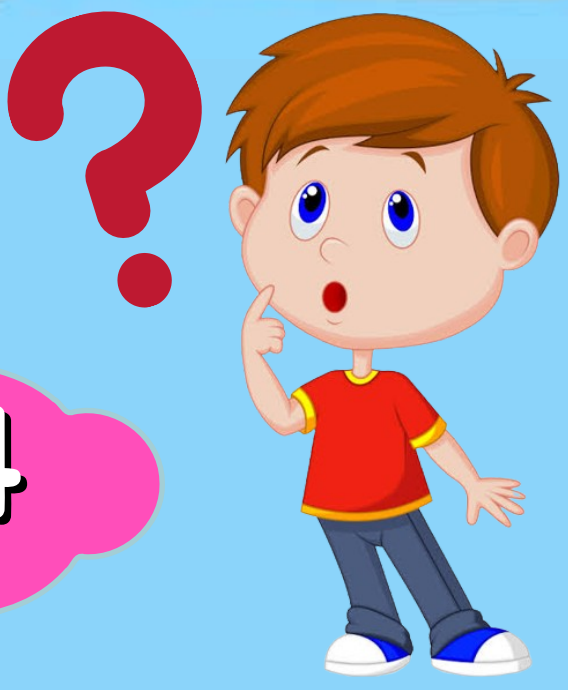

Class 4

BRAINIAC WORKSHEETS

Inspire, Engage, & Educate Young Minds

Written by

Snehasish Mondal

&

Simran Mondal

© https://brainiacworksheets.com/

Name: _____ Date: _____

What's the weather like?

Look at the pictures and circle the correct words

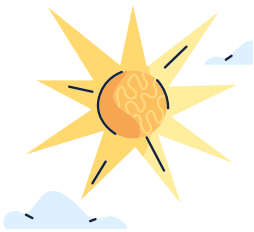 Snowy / Sunny	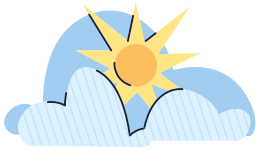 Partly cloudy / Cloudy
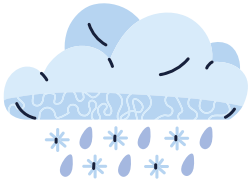 Rainy / Sleeting	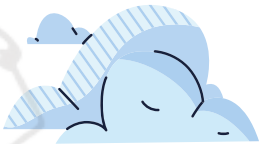 Cloudy / Windy
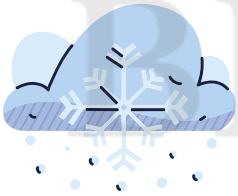 Snowy / Hailing	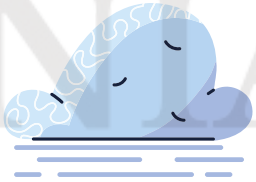 Rainy / Foggy
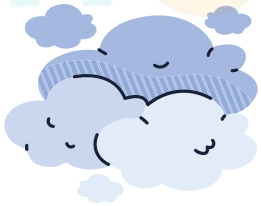 Windy / Stormy	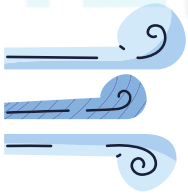 Windy / Foggy
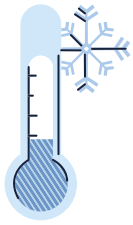 Hot / Cold	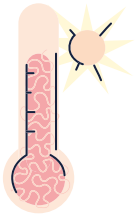 Hot / Cold

© https://brainiacworksheets.com/

Name: _____ Date: _____

Weather words

Look at the pictures and write the words in the correct place

Stormy	Foggy	Partly cloudy	Hot
Windy	Snowy	Thunder	Cold
Sunny	Sleeting	Cloudy	Rainy

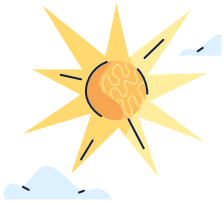	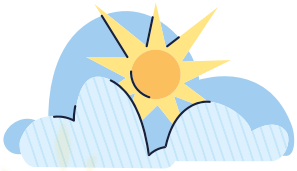	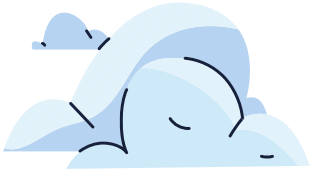
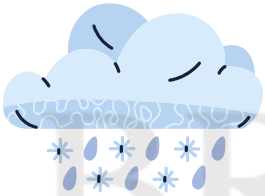	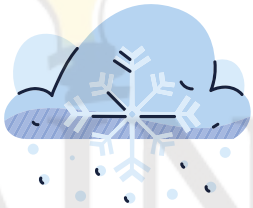	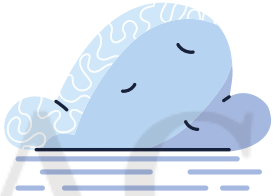
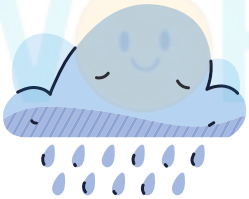	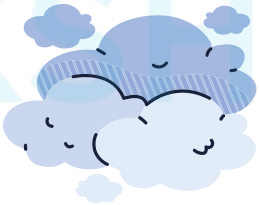	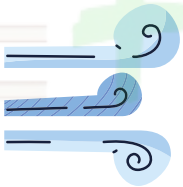
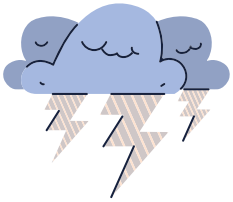	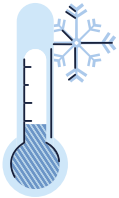	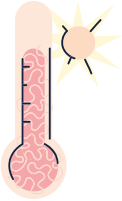

© https://brainiacworksheets.com/

Name: _____ Date: _____

Weather words

Look at the pictures and complete with the correct words

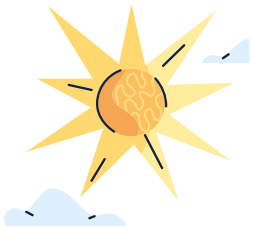	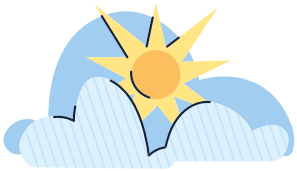	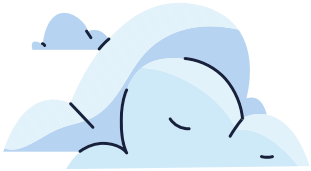
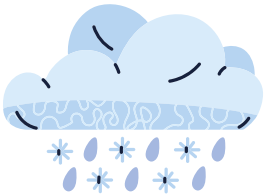	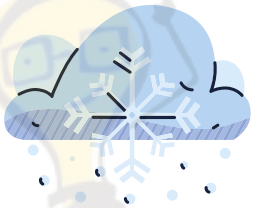	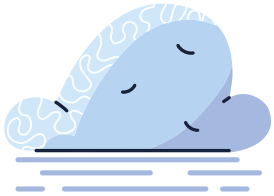
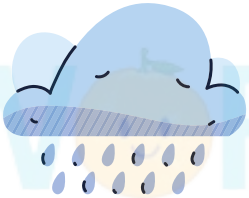	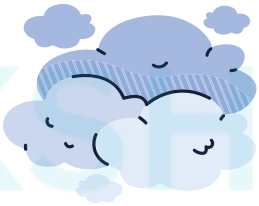	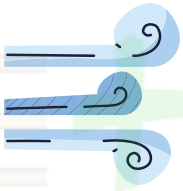
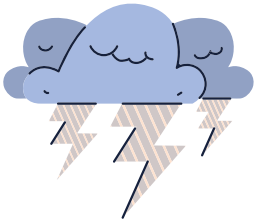	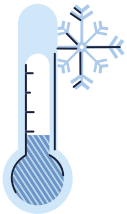	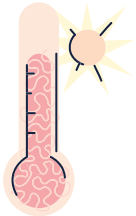

© https://brainiacworksheets.com/

Name: _____ Date: _____

The Weather

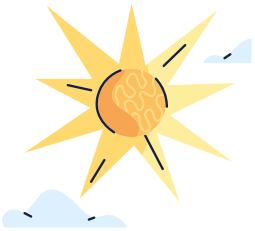

Look and read: Then tick the correct option.

- Sunny ☐
- Lightning ☐
- Rainy ☐

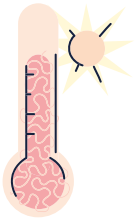

- Hot ☐
- Cold ☐
- Snowy ☐

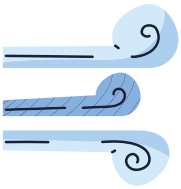

- Sunny ☐
- Windy ☐
- Snowy ☐

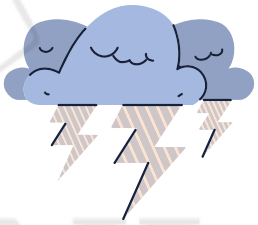

- Windy ☐
- Sunny ☐
- Lightniing ☐

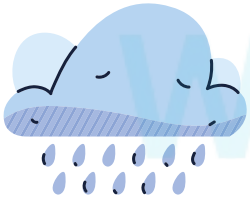

- Snowy ☐
- Stomy ☐
- Rainy ☐

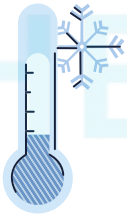

- Cold ☐
- Windy ☐
- Hot ☐

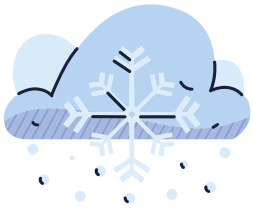

- Snowy ☐
- Hailing ☐
- Cold ☐

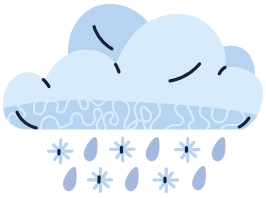

- Windy ☐
- Snowy ☐
- Sleeting ☐

© https://brainiacworksheets.com/

Name: _____ Date: _____

The Weather

Match the drawing with the words. Use different colours.

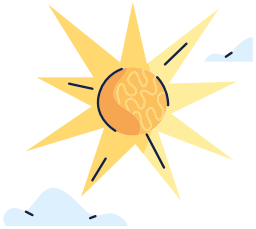

Snowy

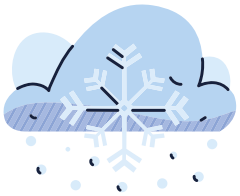

Sunny

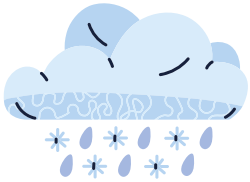

Stormy

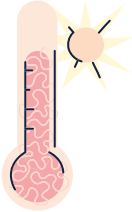

Cold

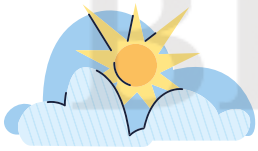

Hot

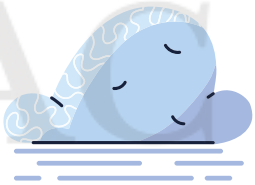

Windy

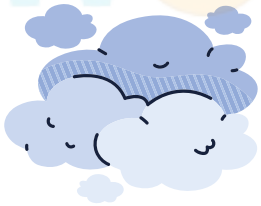

Foggy

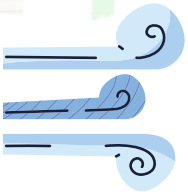

Cloudy

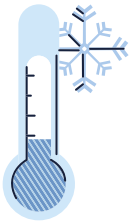

Partly cloudy

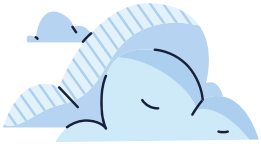

Sleeting

© https://brainiacworksheets.com/

Name: _____ Date: _____

Weather

Solve the letters below to find the weather forecast.

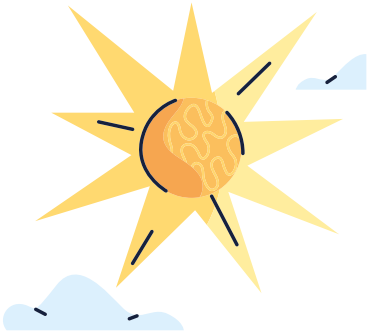

y n u n s

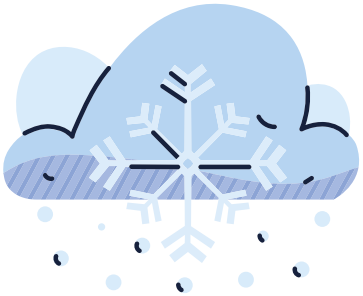

y n w s o

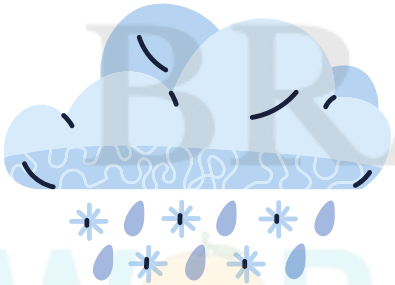

n t e g l s e i

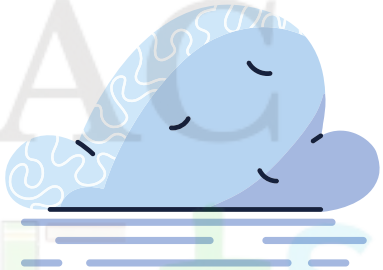

y g f o g

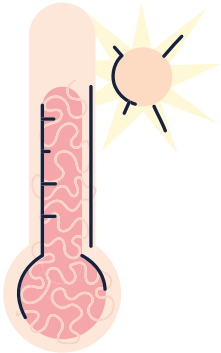

o t h

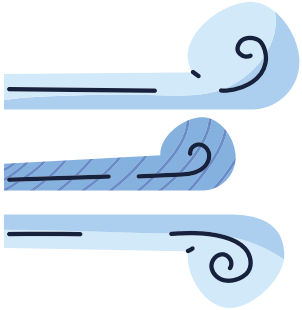

i d n w y

© https://brainiacworksheets.com/

Name: _____ Date: _____

What's the weather like?

Look at the pictures and describe the weather as in the example

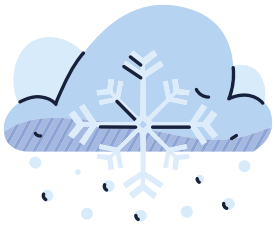

It's snowy

_____

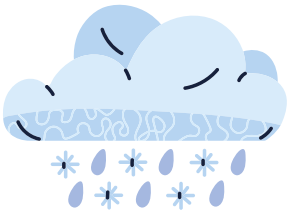

_____

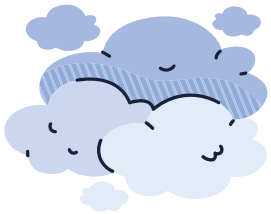

_____

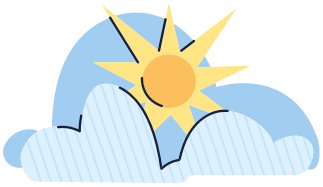

_____

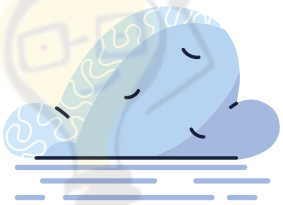

_____

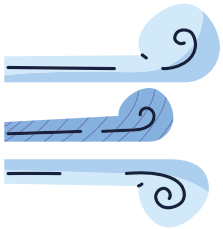

_____

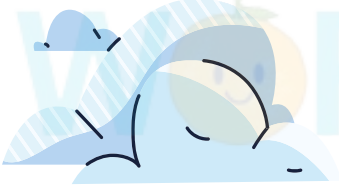

_____

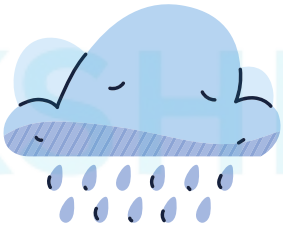

_____

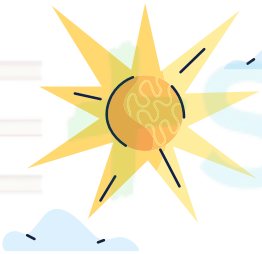

_____

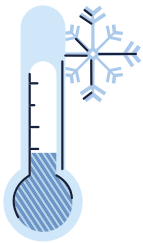

_____

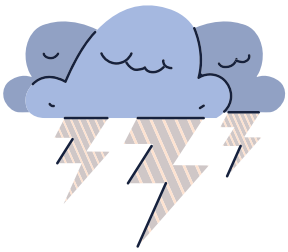

_____

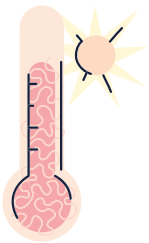

_____

© https://brainiacworksheets.com/

Name: _____ Date: _____

Weather Forecast

Look at the weather forecast chart and answer the questions

MONDAY	TUESDAY	WEDNESDAY	THURSDAY	FRIDAY
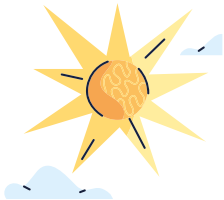	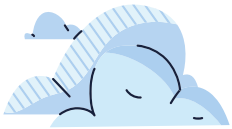	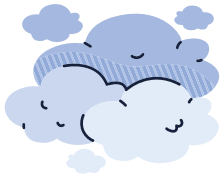	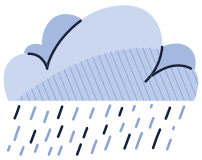	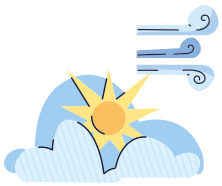

1. What will the weather be like on Monday?

_____

2. What will the weather be like on Tuesday?

_____

3. What will the weather be like on Wednesday?

_____

4. What will the weather be like on Thursday?

_____

5. What will the weather be like on Friday?

_____

© https://brainiacworksheets.com/

Name: _____ Date: _____

Weather Predictions

1 Make weather predictions for the week and draw them in the weather chart.

MONDAY	TUESDAY	WEDNESDAY	THURSDAY	FRIDAY

2 Using the previous chart, write sentences describing the weather of this week.

_____

_____

_____

_____

3 Look at the sky every day and draw the real weather of each day.

MONDAY	TUESDAY	WEDNESDAY	THURSDAY	FRIDAY

4 Using the previous chart, describe the real weather of this week.

_____

_____

_____

_____

_____

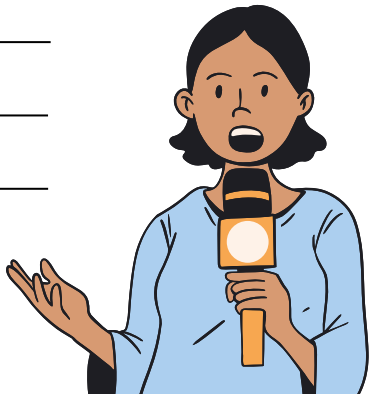

© https://brainiacworksheets.com/

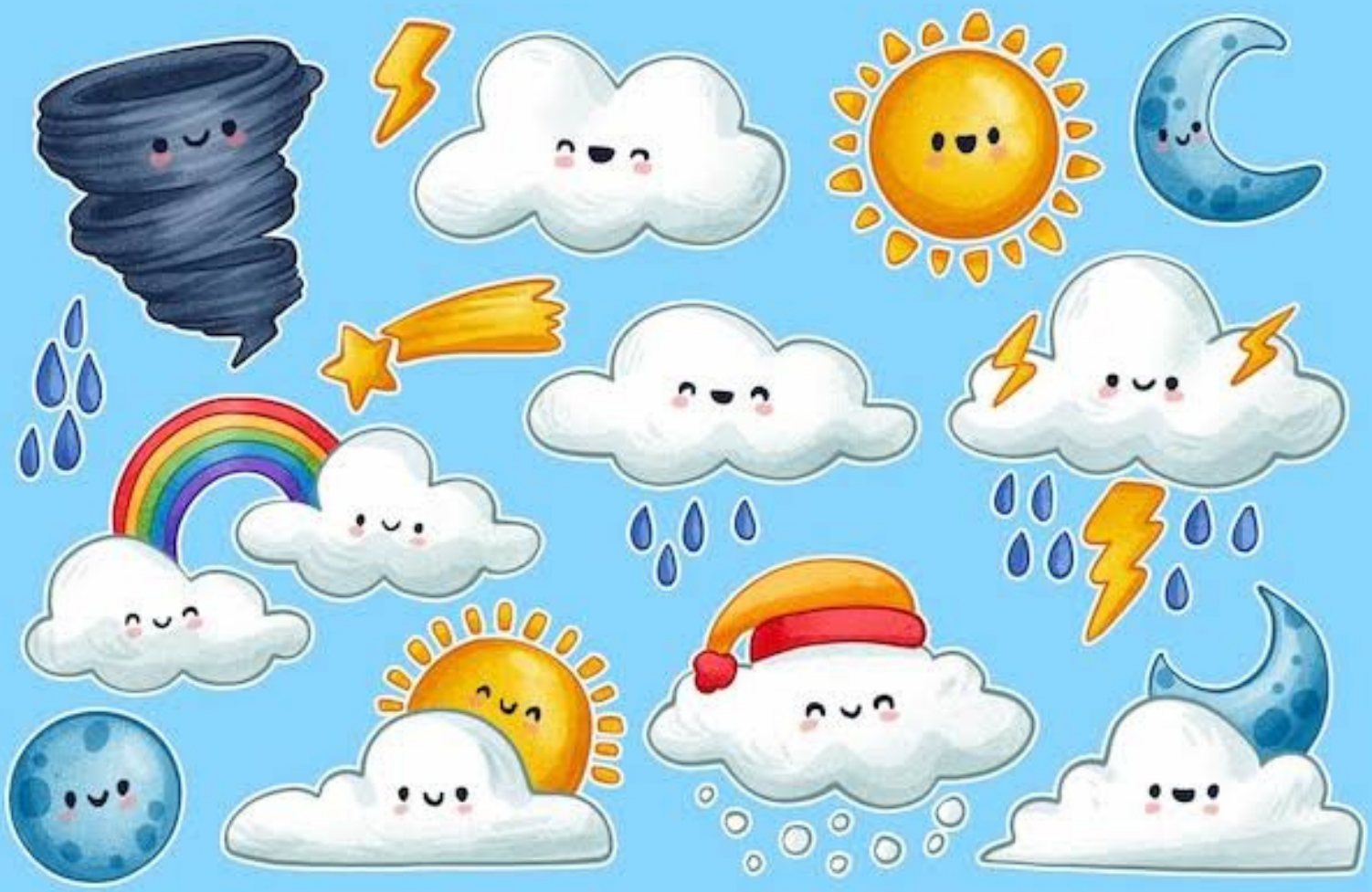

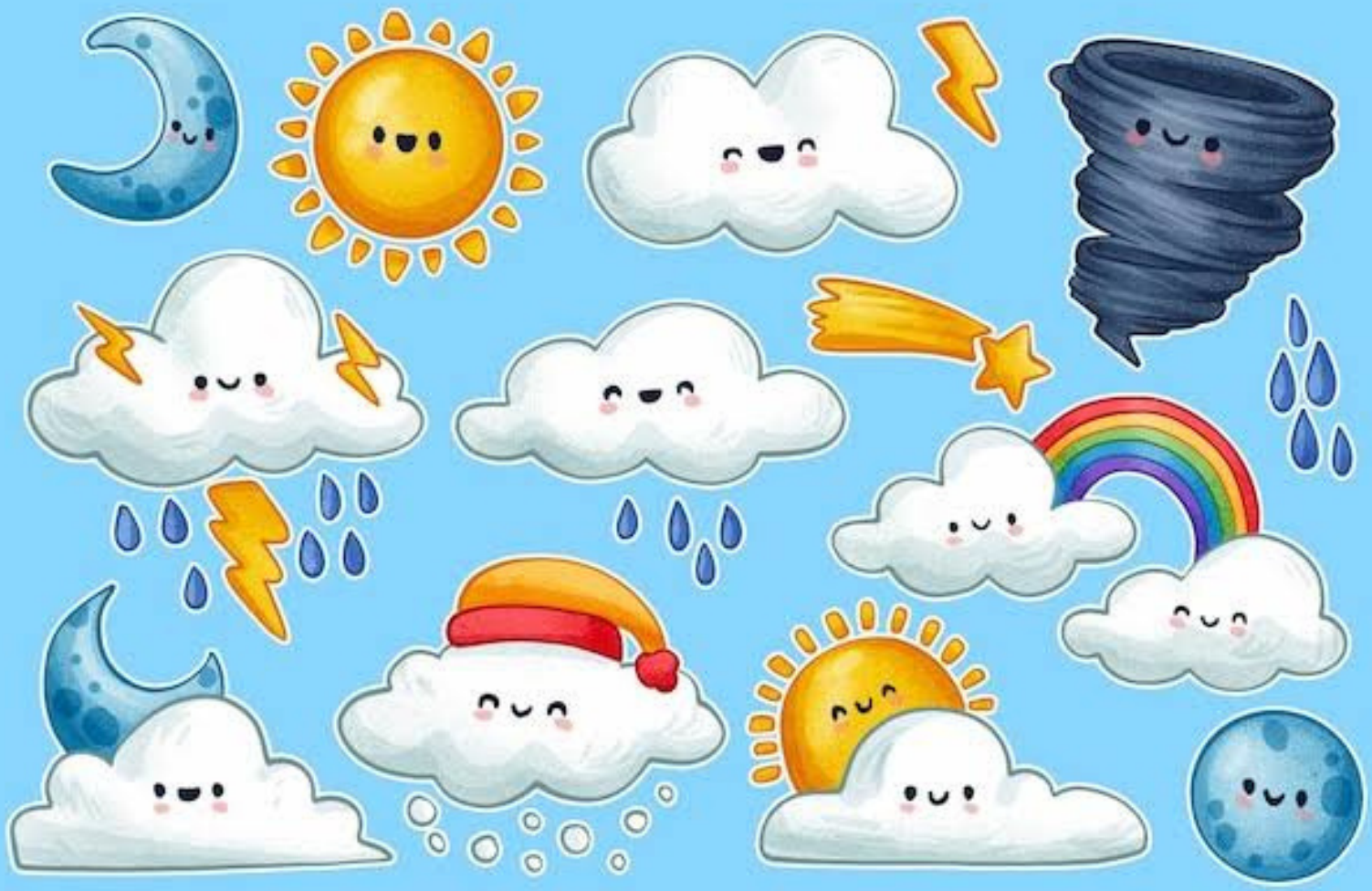