Name: _____ Class: _____

Comparing Numbers with Math Symbols (Less than, Greater than, Equal to)

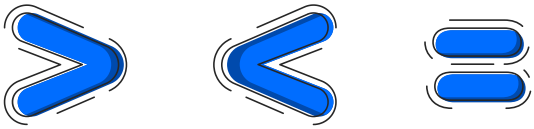

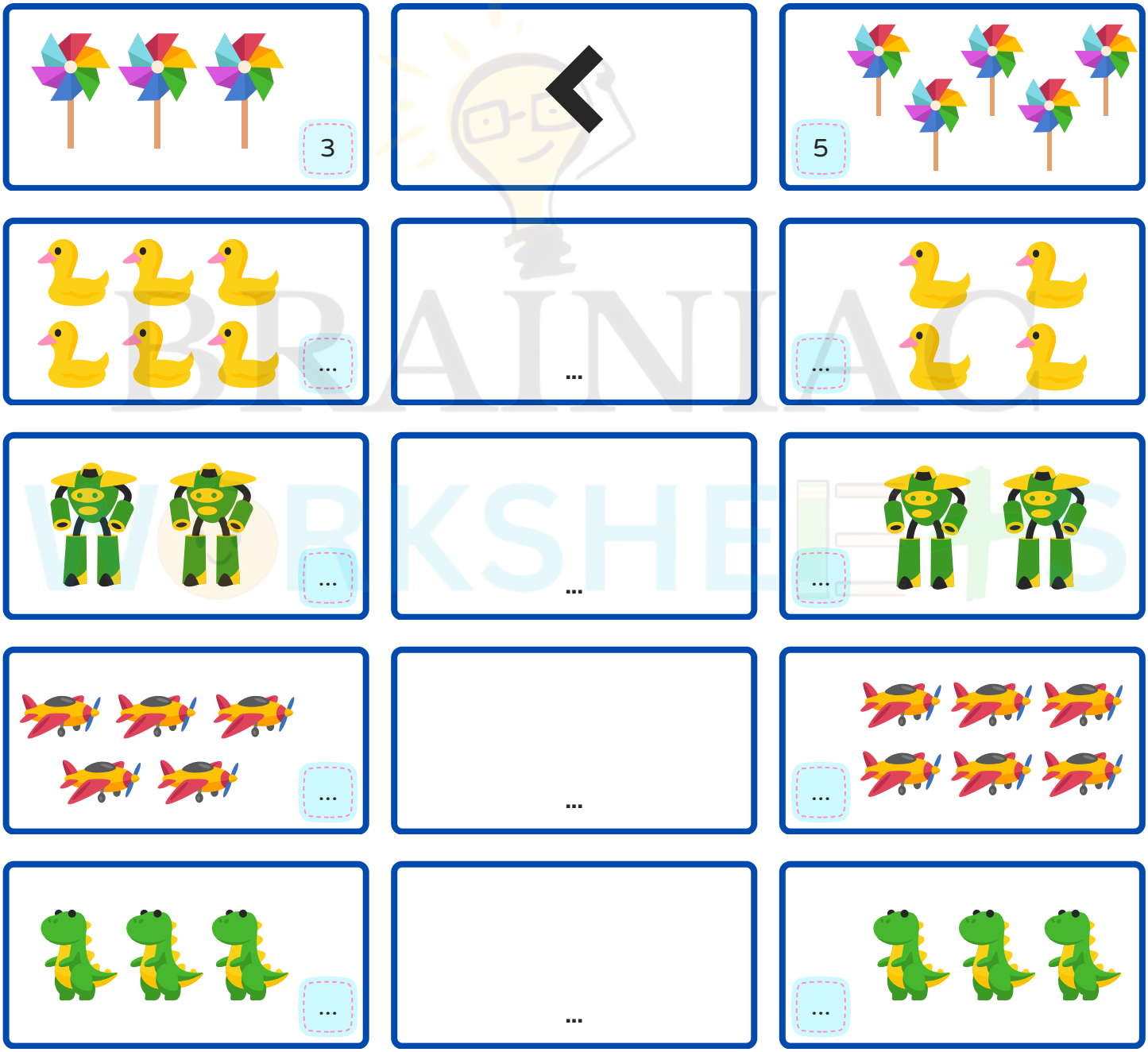

Count the objects in each box. Then, draw the correct symbol in the middle box to show which number is less than, greater than, or equal to the other number. The first one has been done for you.

© https://brainiacworksheets.com/