COUNTING THE VEHICLES

Count the pictures and circle the correct numbers.

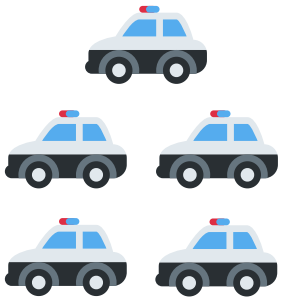

4 / 5 / 3

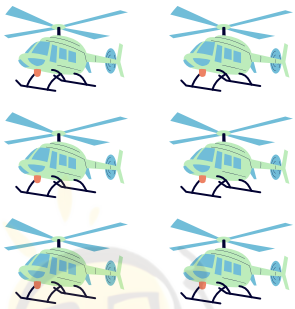

5 / 7 / 6

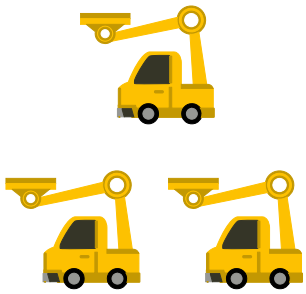

3 / 4 / 6

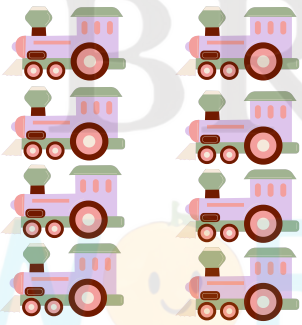

5 / 8 / 7

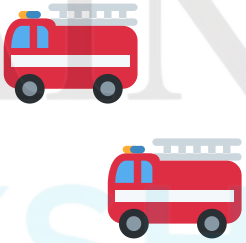

2 / 4 / 3

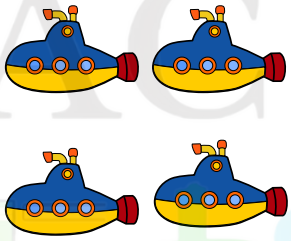

3 / 2 / 4

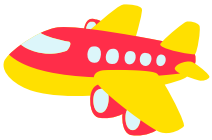

2 / 1 / 7

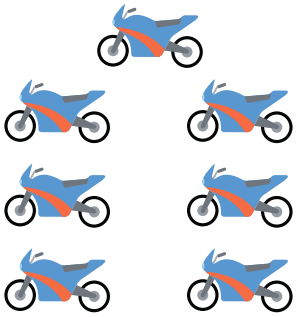

7 / 6 / 4

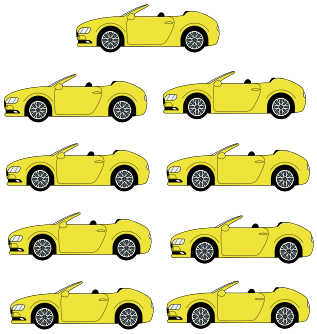

9 / 5 / 7

© https://brainiacworksheets.com/