SHAPES COUNTING

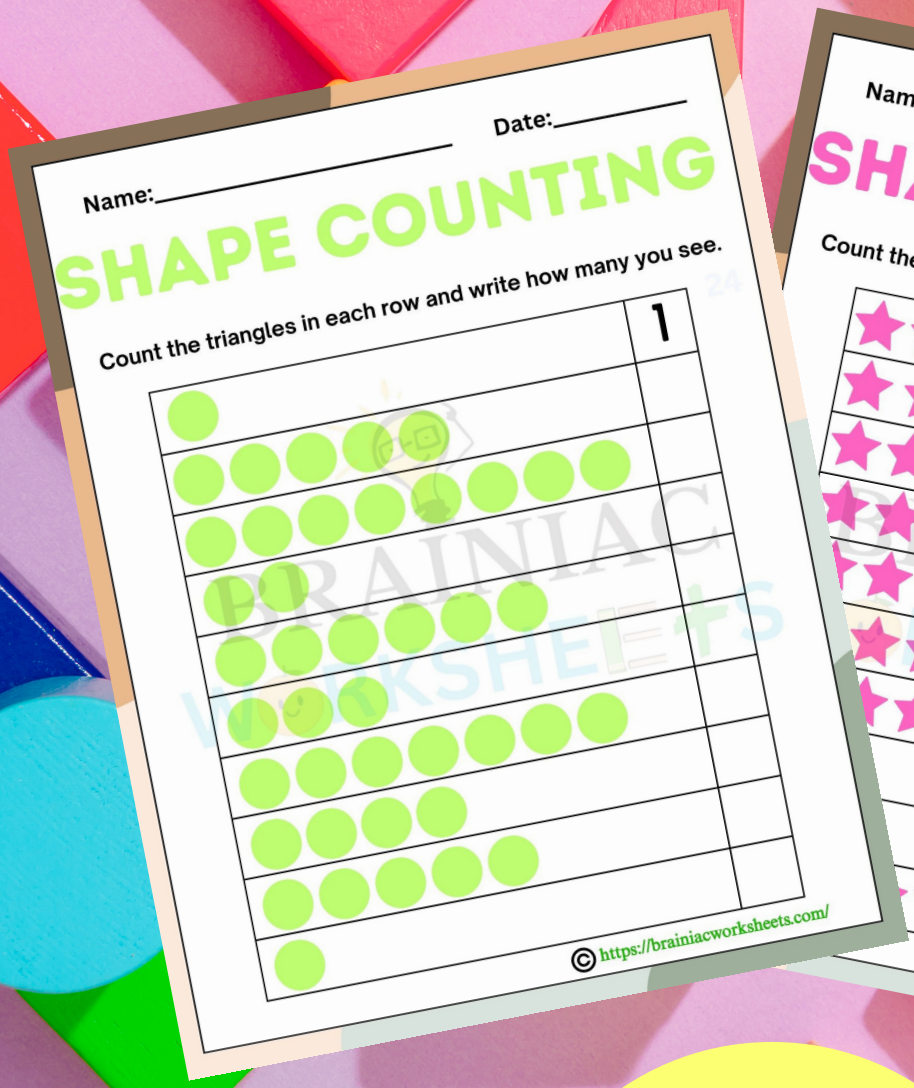

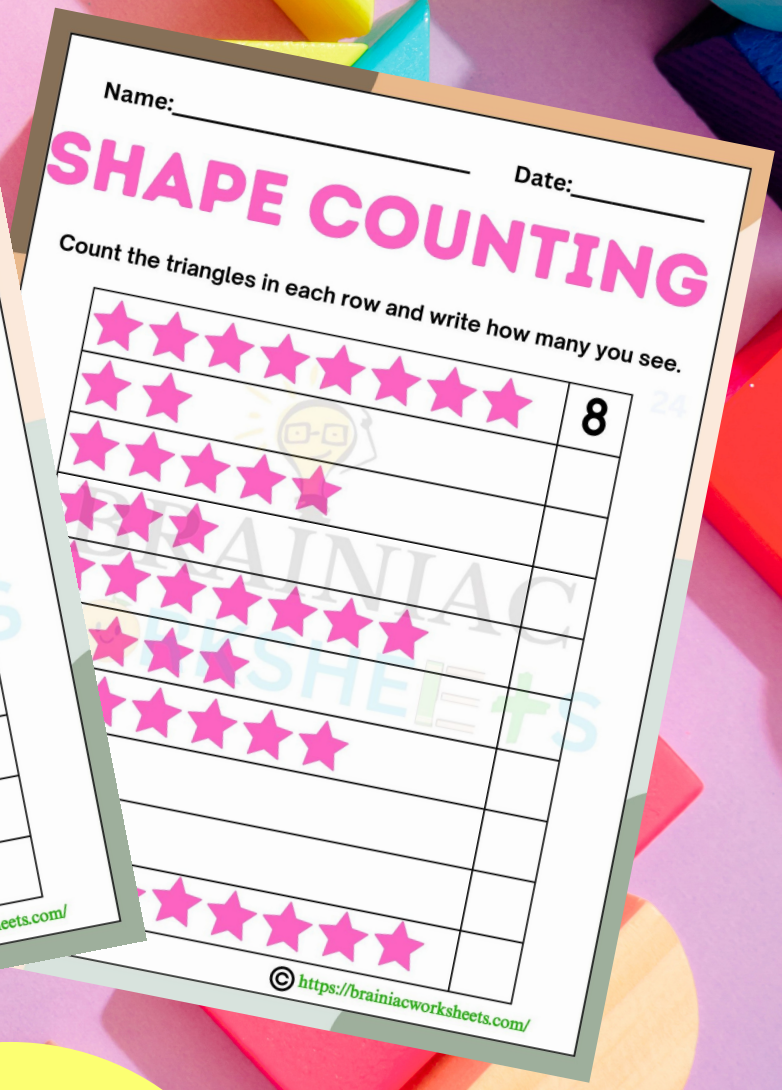

Lkg

WORKBOOK

BRAINIAC WORKSHEETS

Inspire, Engage, & Educate Young Minds

Written by

Snehasish Mondal

&

Simran Mondal

© https://brainiacworksheets.com/

Name:_____ Date:_____

SHAPE COUNTING

Count the circles in each row and write how many you see.

♥ ♥ ♥ ♥ ♥	5
♥ ♥ ♥ ♥ ♥ ♥ ♥ ♥	
♥ ♥	
♥ ♥ ♥ ♥	
♥ ♥ ♥ ♥ ♥ ♥	
♥	
♥ ♥ ♥ ♥ ♥ ♥ ♥	
♥ ♥ ♥	
♥ ♥ ♥ ♥ ♥	
♥ ♥ ♥ ♥ ♥ ♥ ♥	

© https://brainiacworksheets.com/

Name:_____ Date:_____

SHAPE COUNTING

Count the squares in each row and write how many you see.

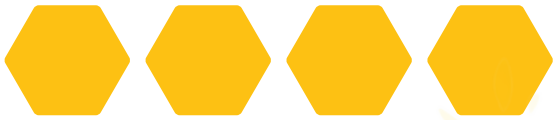	4
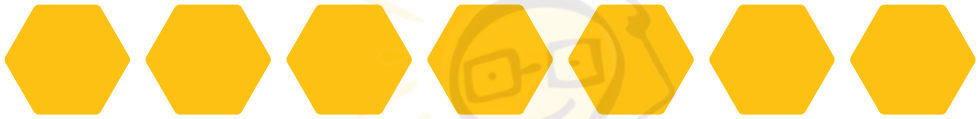	
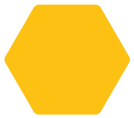	
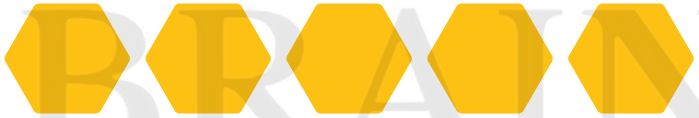	
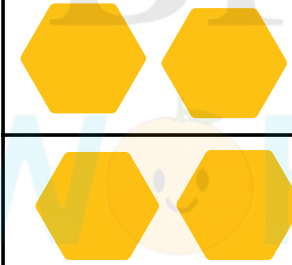	
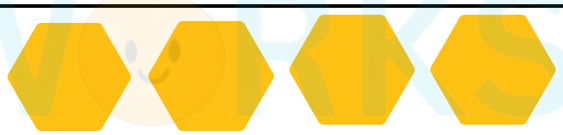	
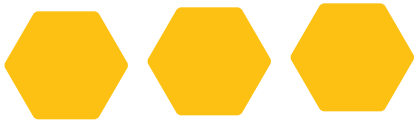	
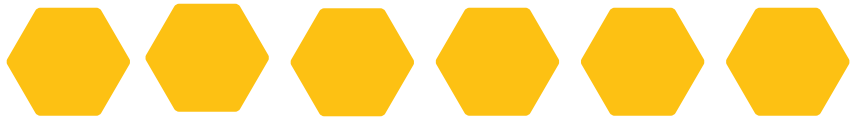	
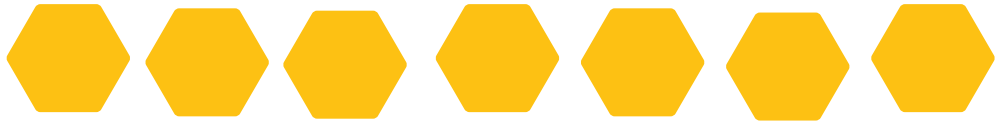	
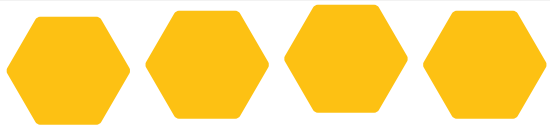	

© https://brainiacworksheets.com/

Name:_____ Date:_____

SHAPE COUNTING

Count the triangles in each row and write how many you see.

	3

© https://brainiacworksheets.com/

Name:_____ Date:_____

SHAPE COUNTING

Count the triangles in each row and write how many you see.

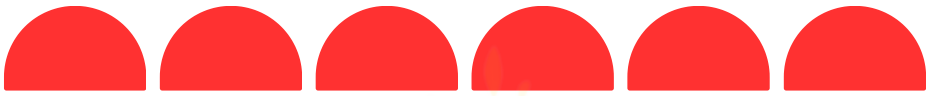	6
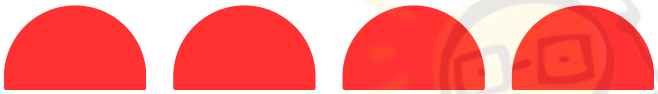	
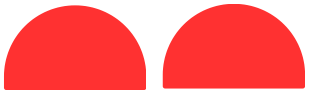	
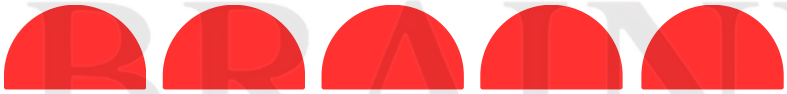	
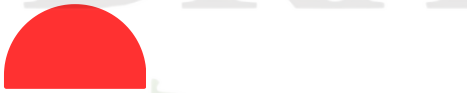	
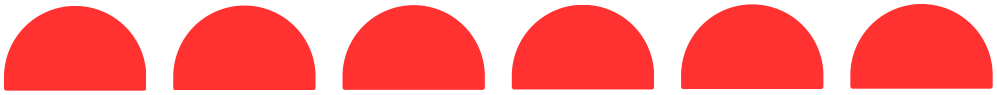	
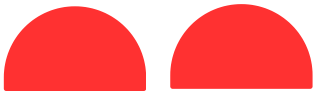	
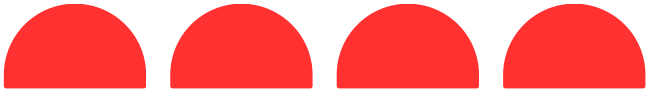	
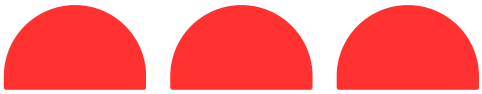	

© https://brainiacworksheets.com/

Name:_____ Date:_____

SHAPE COUNTING

Count the triangles in each row and write how many you see.

	1

© https://brainiacworksheets.com/

Name:_____ Date:_____

SHAPE COUNTING

Count the triangles in each row and write how many you see.

★★★★★★★★	8
★★	
★★★★★	
★★★	
★★★★★★★	
★★★★	
★★★★★★	
★	
★★	
★★★★★★★★	

© https://brainiacworksheets.com/

Name:_____ Date:_____

SHAPE COUNTING

Count the triangles in each row and write how many you see.

▲ ▲	2
▲ ▲ ▲ ▲ ▲ ▲ ▲ ▲	
▲ ▲ ▲	
▲ ▲ ▲ ▲ ▲	
▲	
▲ ▲ ▲ ▲ ▲ ▲ ▲	
▲ ▲ ▲ ▲	
▲ ▲ ▲ ▲ ▲ ▲	
▲ ▲ ▲	
▲ ▲ ▲ ▲ ▲ ▲ ▲ ▲	

© https://brainiacworksheets.com/

Name:_____ Date:_____

SHAPE COUNTING

Count the triangles in each row and write how many you see.

◆◆◆	3
◆◆◆◆◆◆◆◆◆	
◆◆◆◆◆◆	
◆	
◆◆◆◆	
◆◆	
◆◆◆◆◆	
◆◆◆◆◆◆◆◆	
◆◆◆	
◆◆◆◆◆	

© https://brainiacworksheets.com/

Name:_____ Date:_____

SHAPE COUNTING

Count the triangles in each row and write how many you see.

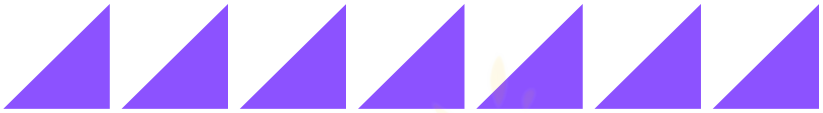	7
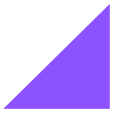	
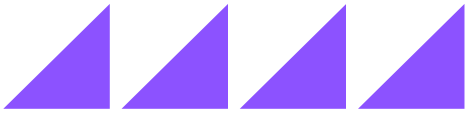	
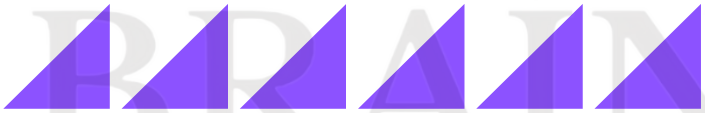	
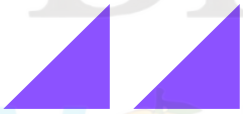	
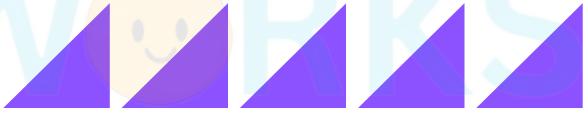	
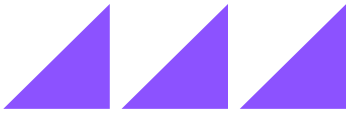	
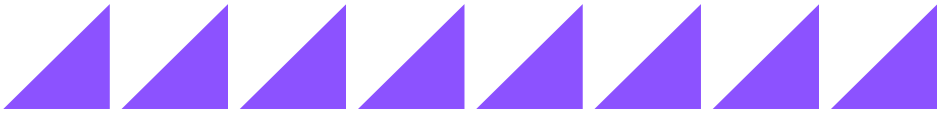	
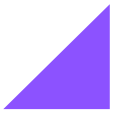	
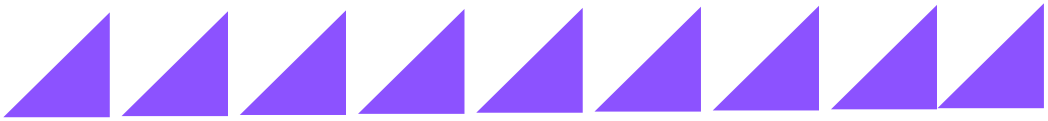	

© https://brainiacworksheets.com/

Name:_____ Date:_____

SHAPE COUNTING

Count the triangles in each row and write how many you see.

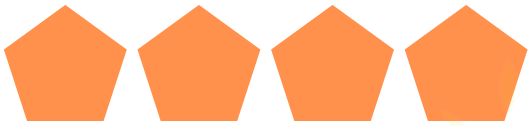	4
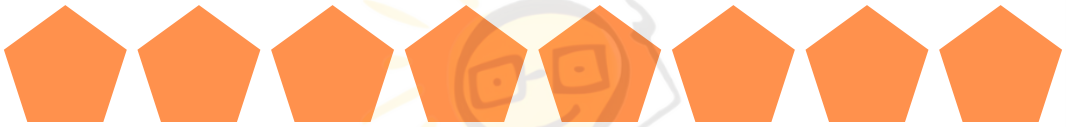	
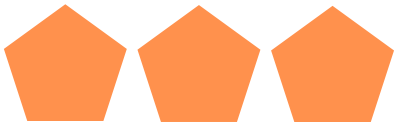	
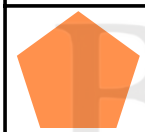	
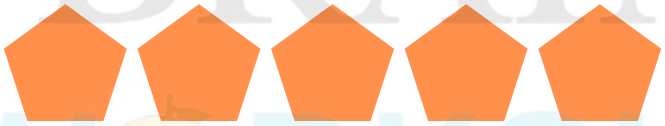	
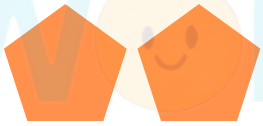	
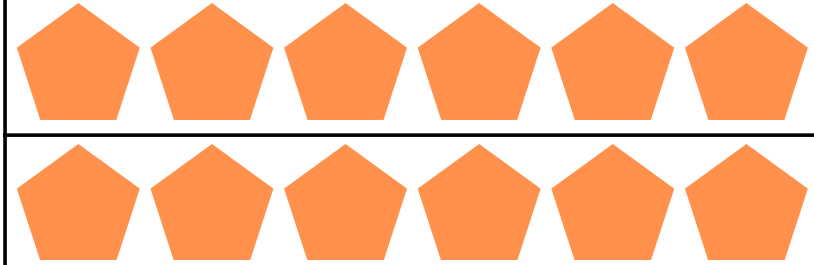	
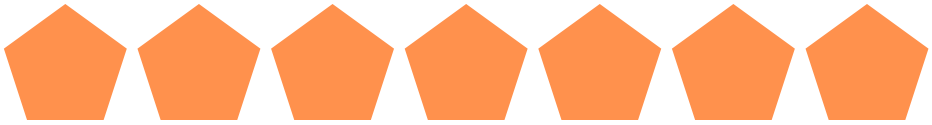	
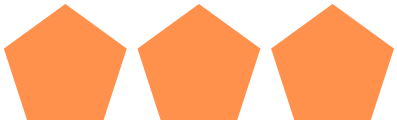	
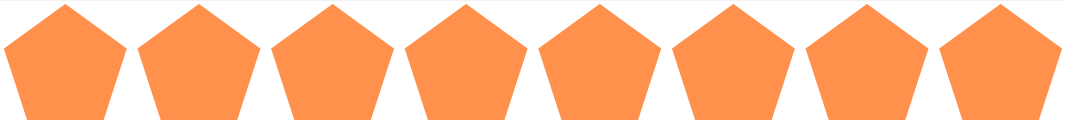	

© https://brainiacworksheets.com/

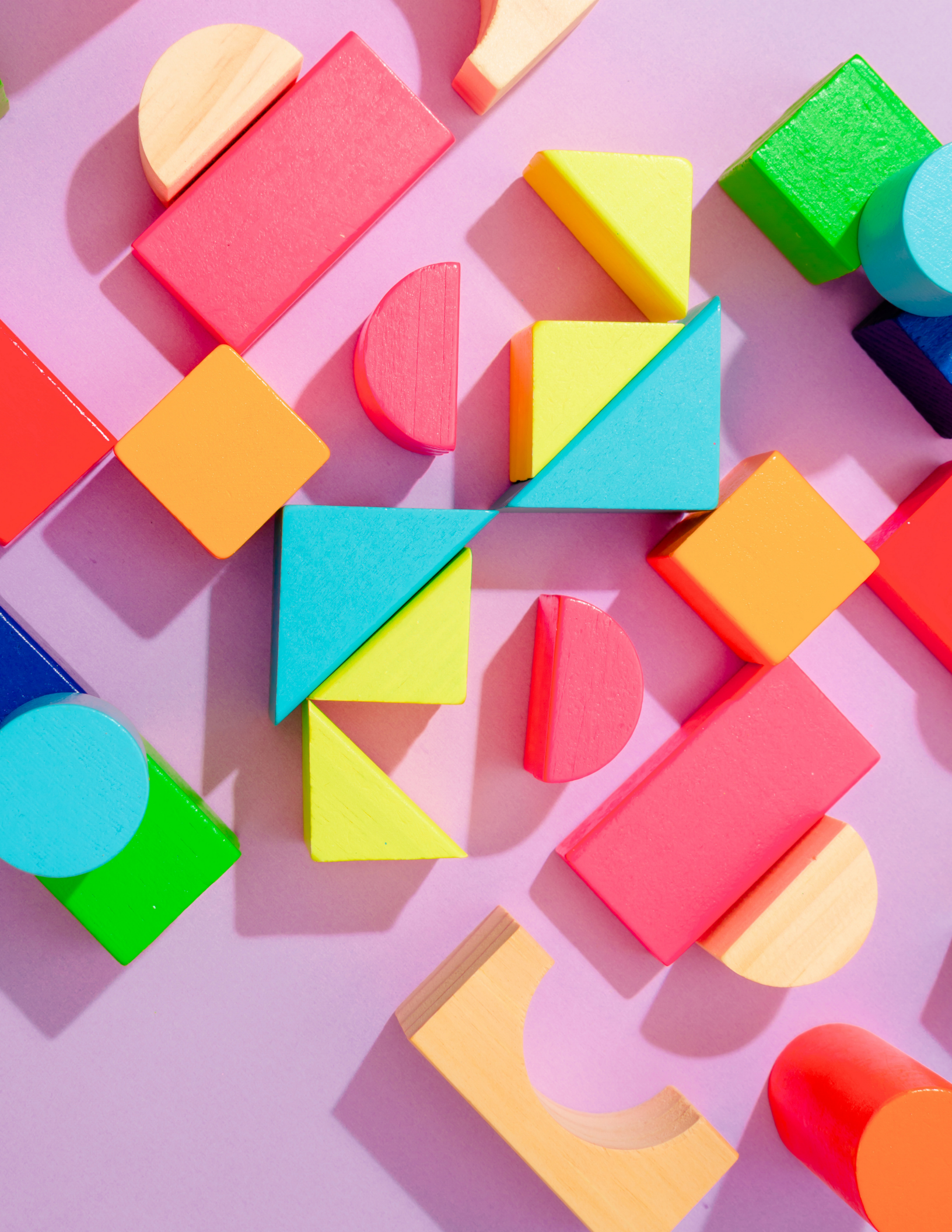