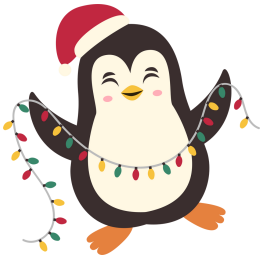

Christmas Counting

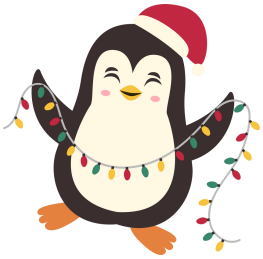

Directions: Count each set of objects and write the correct number.

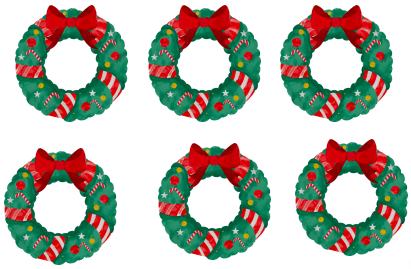

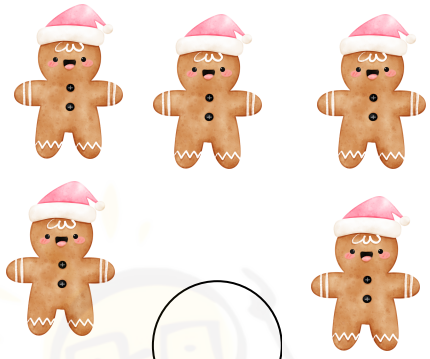

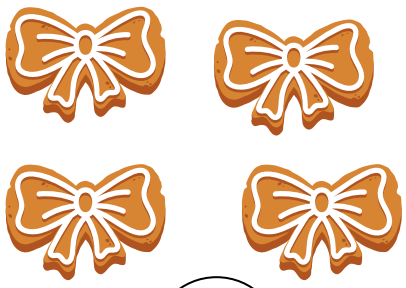

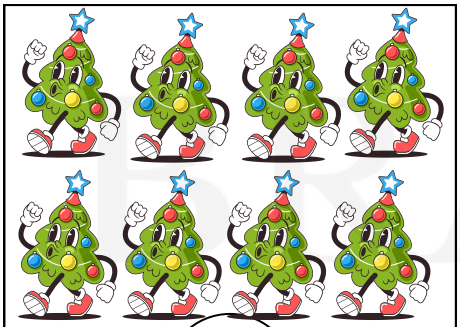

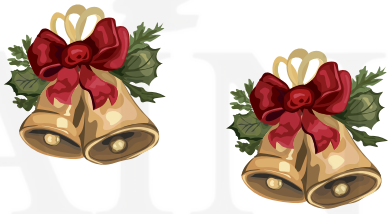

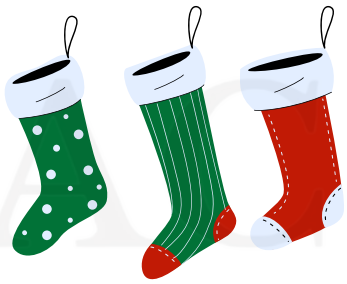

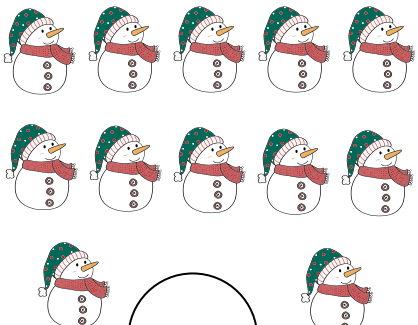

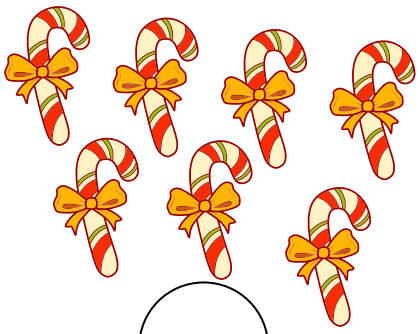

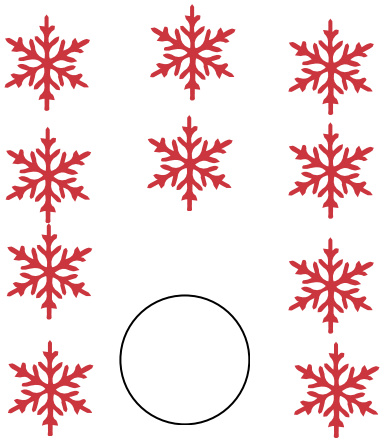

© https://brainiacworksheets.com/