CLIMB THE LADDER

Double the decimals each rung of the ladder, all the way to the top. Estimate what you think the answer will be, before you start.

ESTIMATE:

0.24

0.12

0.06

ESTIMATE:

0.09

ESTIMATE:

0.15

HOW DID THAT GO? REFLECT:

© https://brainiacworksheets.com/