Finding Volume

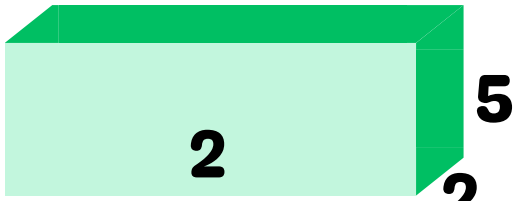

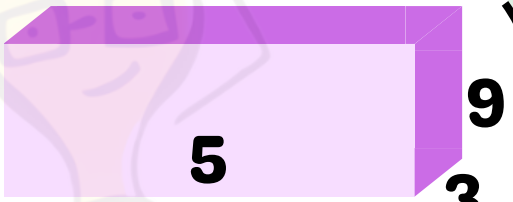

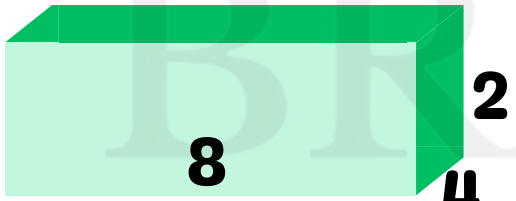

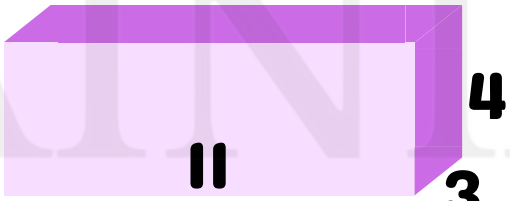

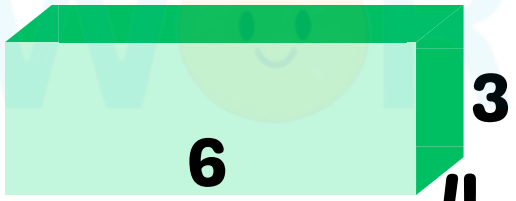

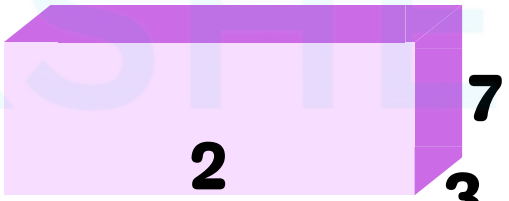

Calculate the volume of each figure. The options of answers are given on the right.

Volume = 42

Volume = 135

Volume = 64

Volume = 132

Volume = 20

Volume = 72

© https://brainiacworksheets.com/